WHICH SET OF BLOCKS ARE USED TO MAKE THE TOWER?

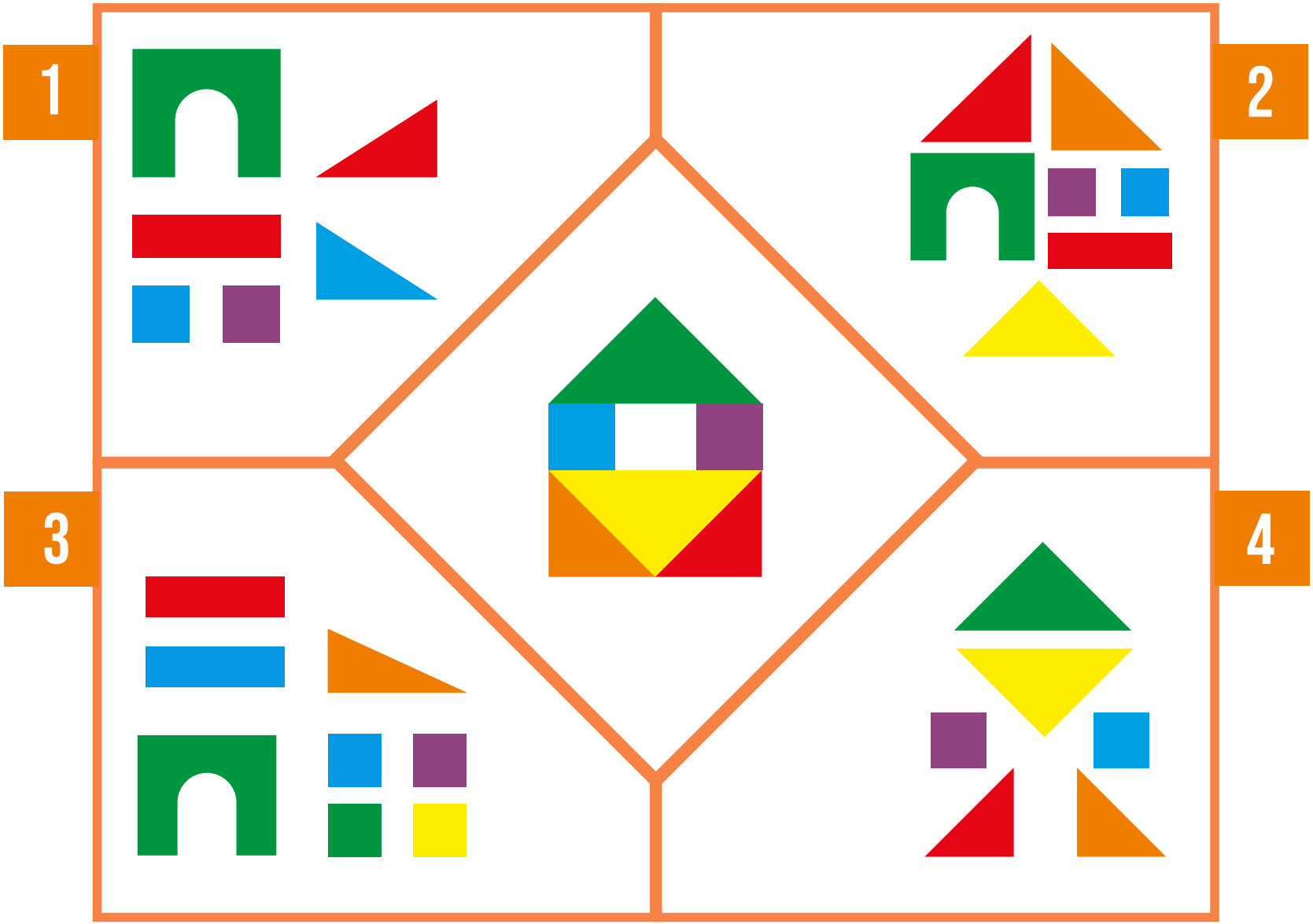

www.YourTherapySource.com

WHICH SET OF BLOCKS ARE USED TO MAKE THE TOWER?

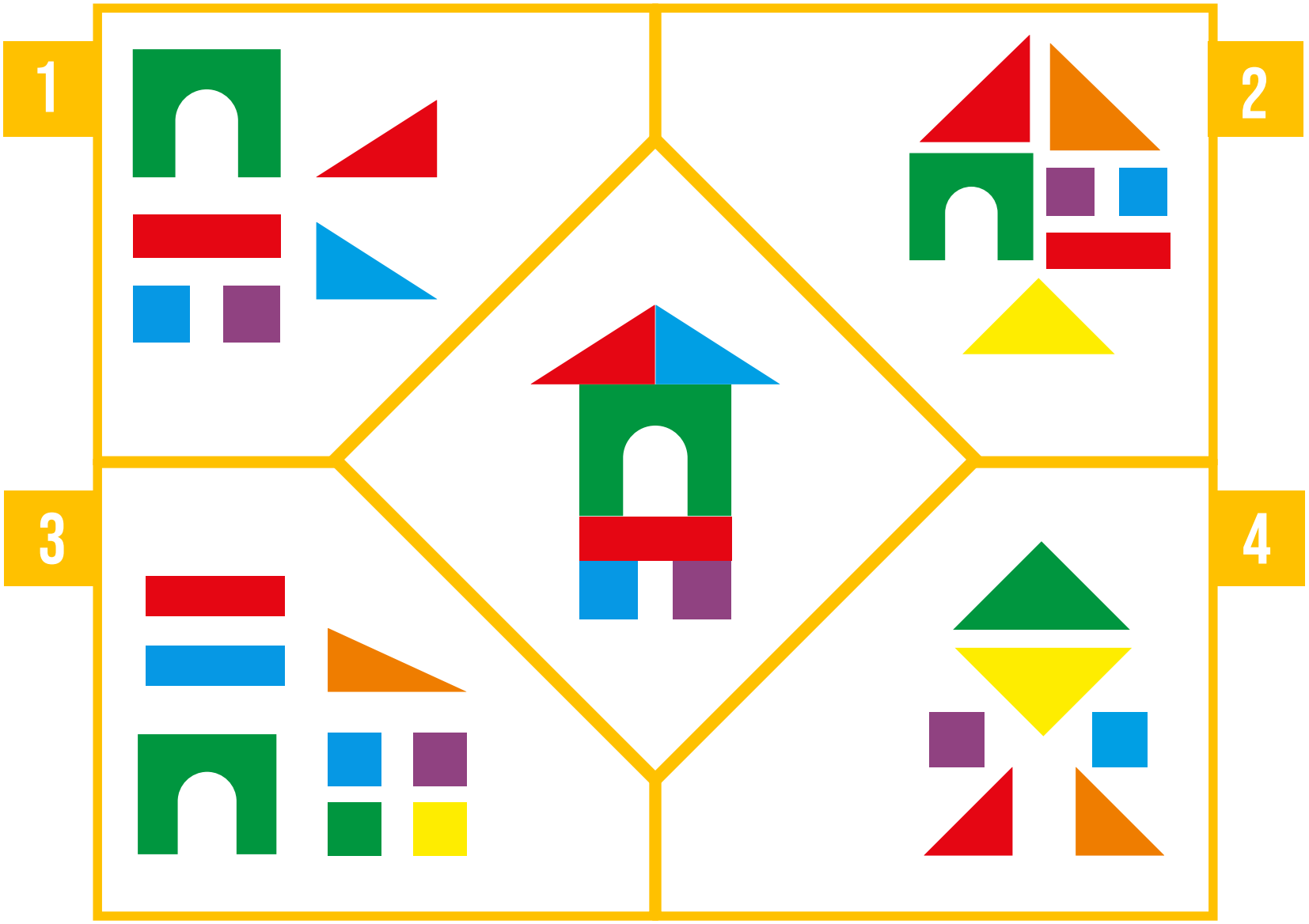

www.YourTherapySource.com

WHICH SET OF BLOCKS ARE USED TO MAKE THE TOWER?

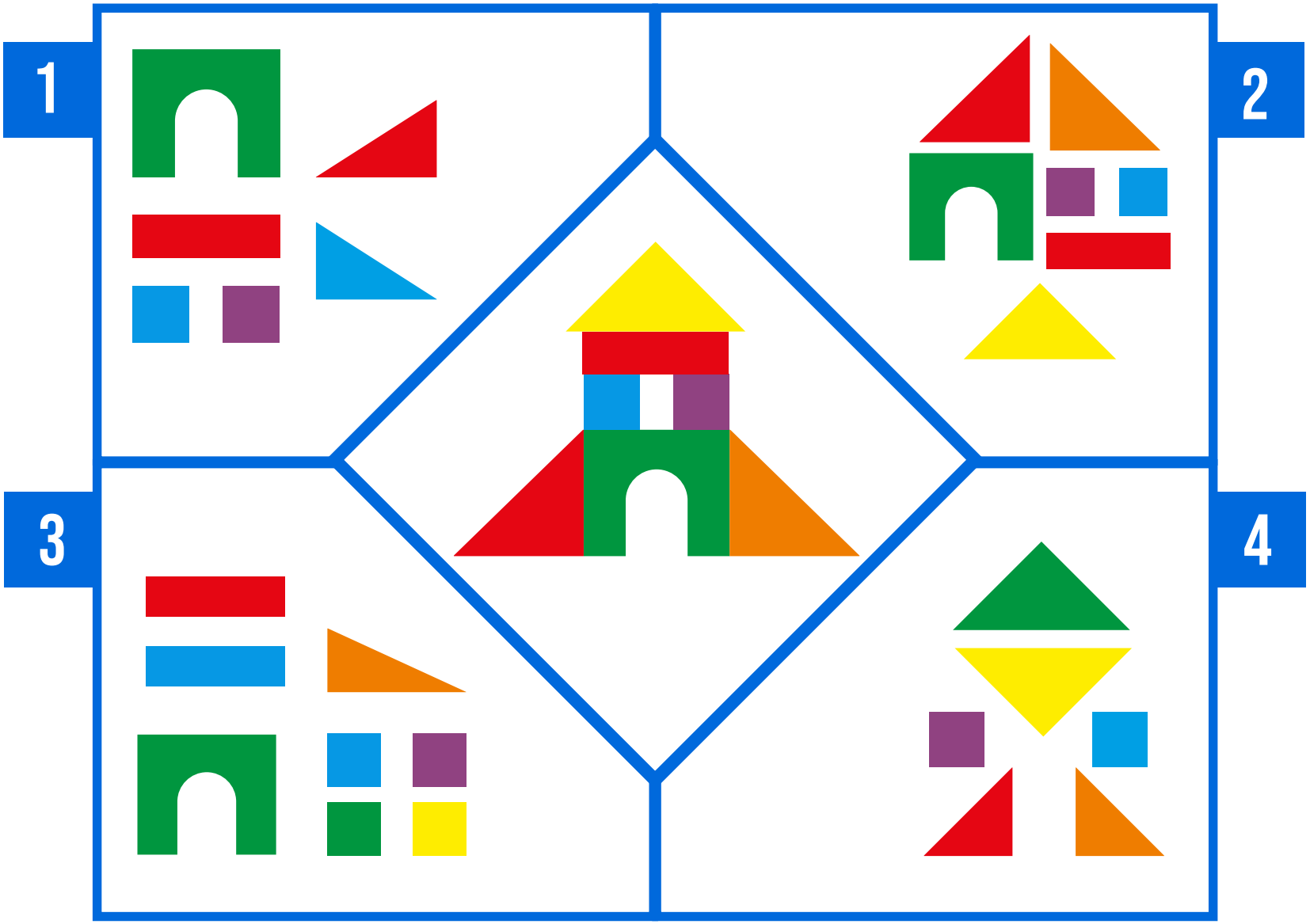

www.YourTherapySource.com

WHICH SET OF BLOCKS ARE USED TO MAKE THE TOWER?

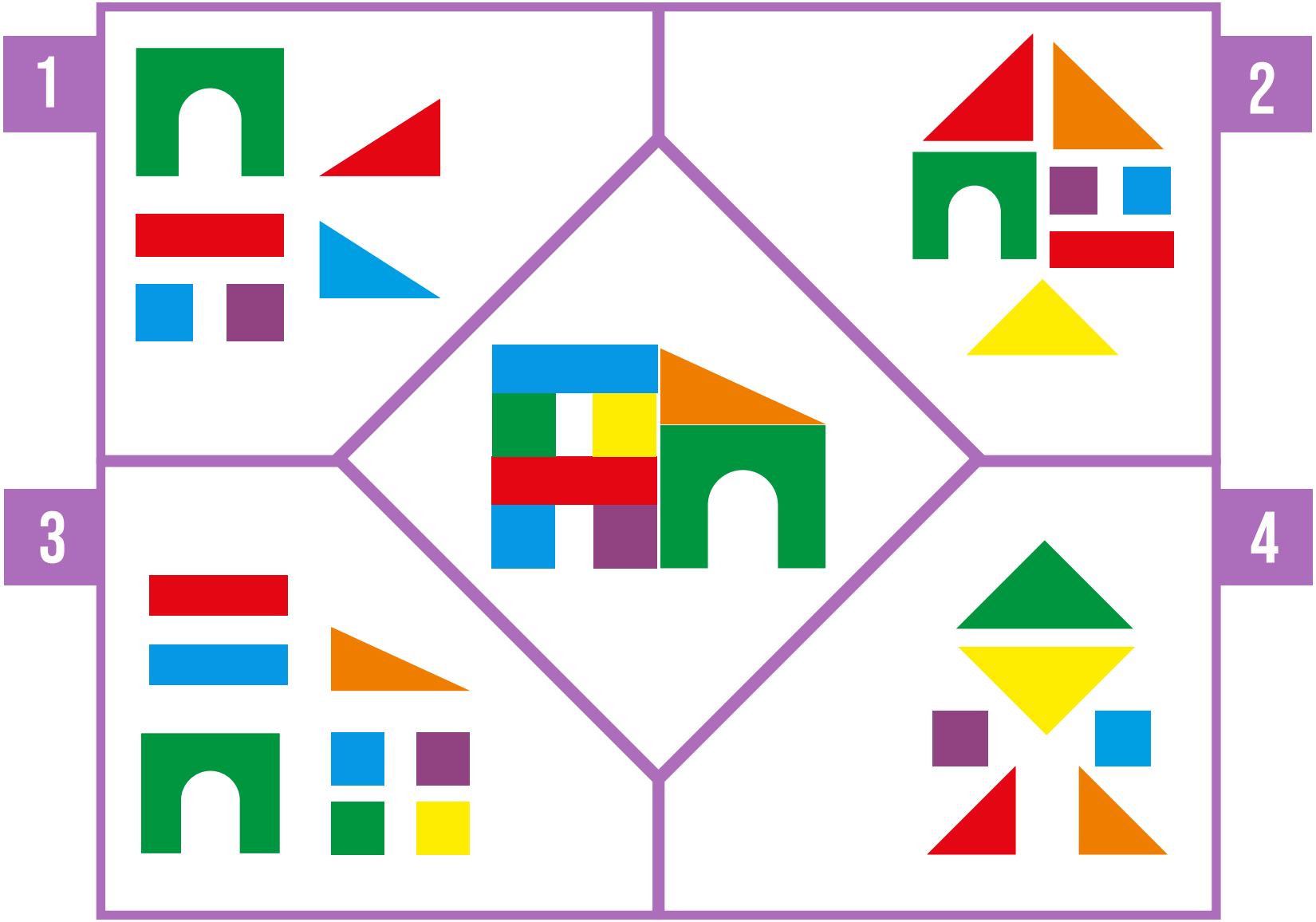

www.YourTherapySource.com

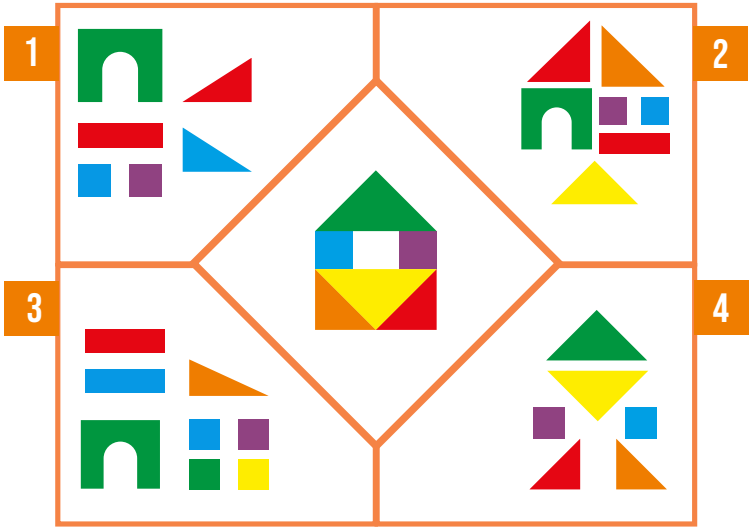

Puzzle 1

WHICH SET OF BLOCKS ARE USED TO MAKE THE TOWER?

www.YourTherapySource.com

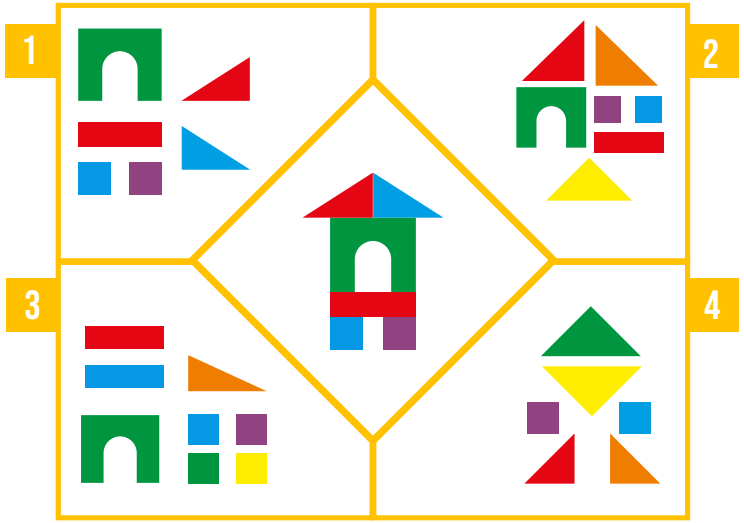

Puzzle 2

WHICH SET OF BLOCKS ARE USED TO MAKE THE TOWER?

www.YourTherapySource.com

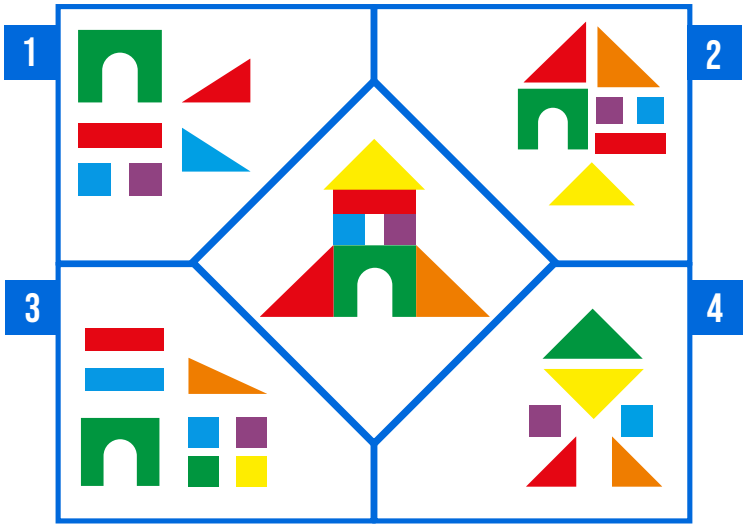

Puzzle 3

WHICH SET OF BLOCKS ARE USED TO MAKE THE TOWER?

www.YourTherapySource.com

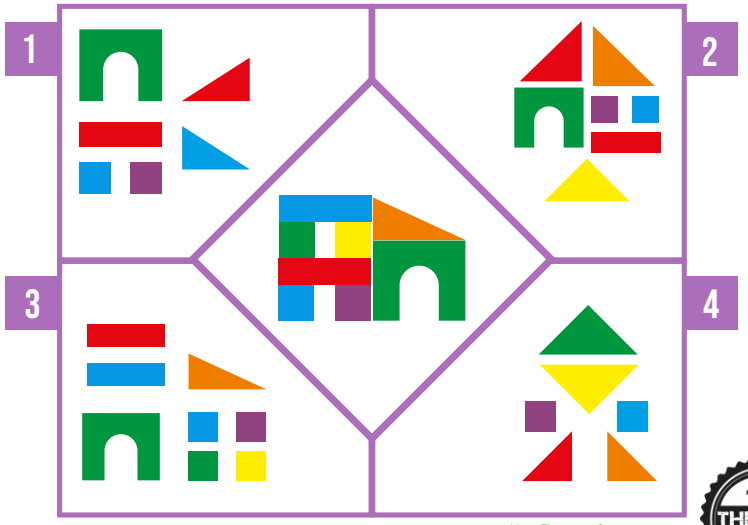

Puzzle 4

WHICH SET OF BLOCKS ARE USED TO MAKE THE TOWER?

www.YourTherapySource.com

SOLUTIONS

Puzzle 1 = 4
Puzzle 2 = 1
Puzzle 3 = 2
Puzzle 4 = 3

Illustrations by kos911 used under a Shutterstock license.

GET MORE VISUAL SPATIAL PUZZLES AT

WWW.YOURTHERAPYSOURCE.COM/PRODUCT-CATEGORY/VISUAL/